Recognise 2-D and 3-D shapes

1

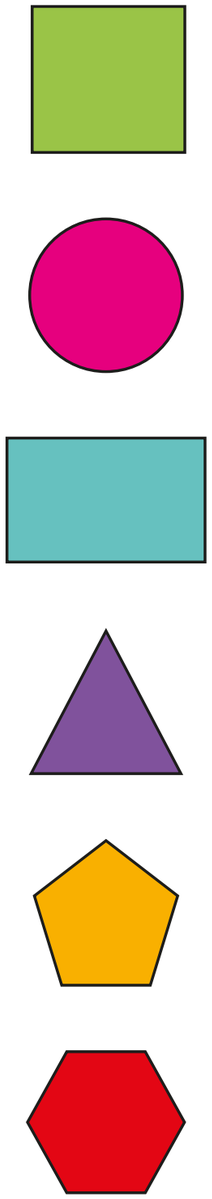

Match the shape to its name.

circle

hexagon

pentagon

square

triangle

rectangle

2

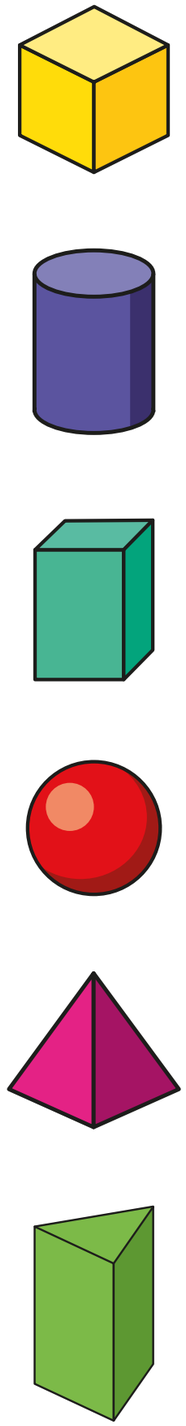

Match the shape to its name.

cuboid

triangular prism

cube

pyramid

sphere

cylinder

© White Rose Maths 2022

3

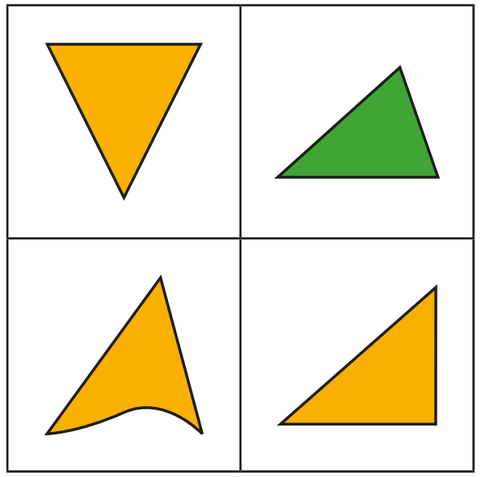

Which shape is the odd one out?
Tick your answer.

Why did you choose this shape?

4

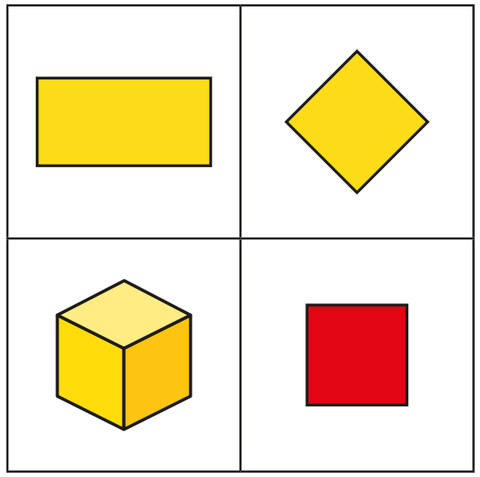

Which shape is the odd one out?
Tick your answer.

Compare answers with a partner.

5

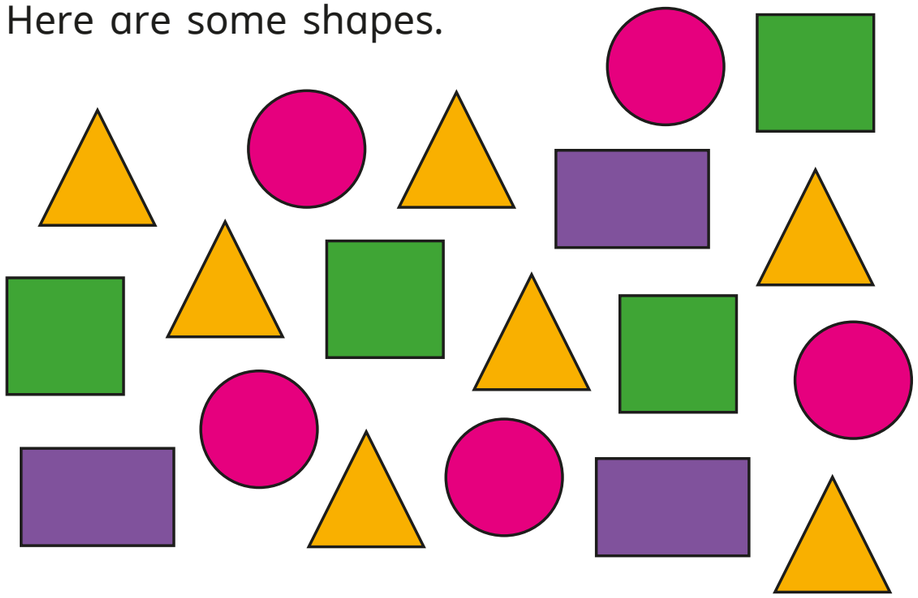

Here are some shapes.

How many of each shape are there?
Complete the table.

Shape	Total
triangle	
circle	
square	
rectangle	

How did you count them?

How do you know you have got them all?

Talk about it with a partner.

© White Rose Maths 2022